Find a part

1 Draw counters to complete the part-whole models.

a)

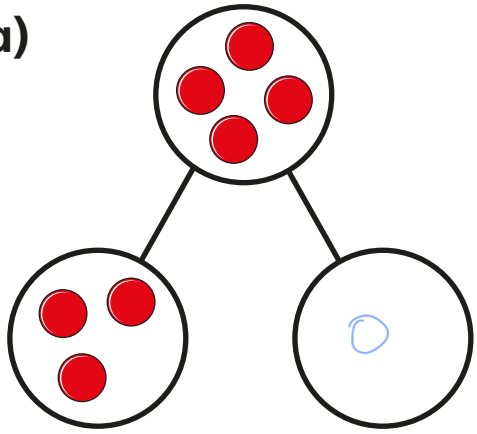

c)

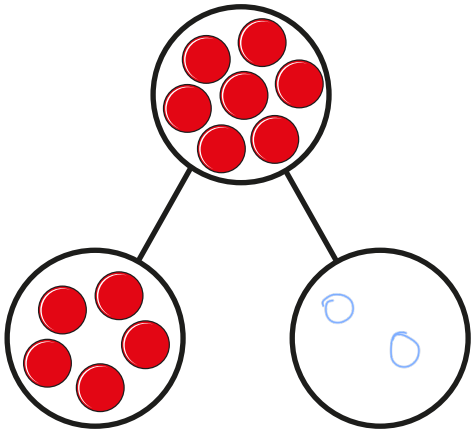

b)

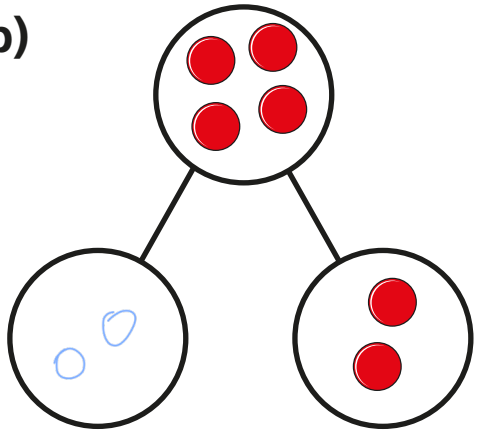

d)

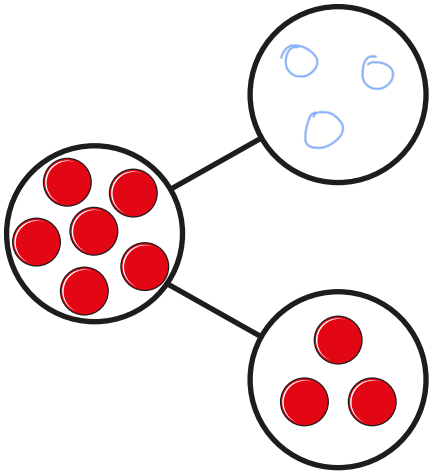

2 Complete the part-whole models.
Complete the sentences.

a)

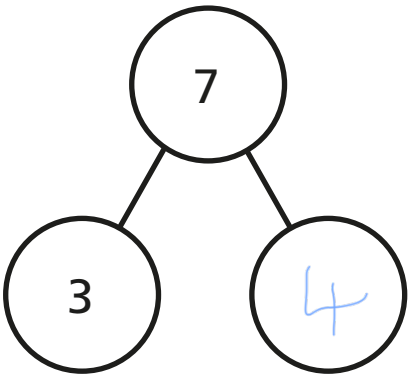

The whole is [7]

[3] is a part.

[4] is a part.

b)

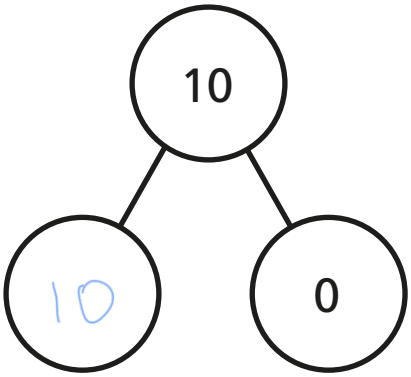

The whole is [10]

[10] is a part.

[0] is a part.

3

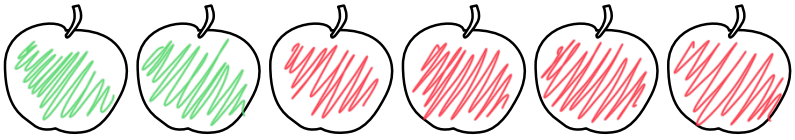

There are 6 apples in total.

2 apples are green.

The rest are red.

Colour the apples.

Complete the number sentence. 2 + [4] = 6

4

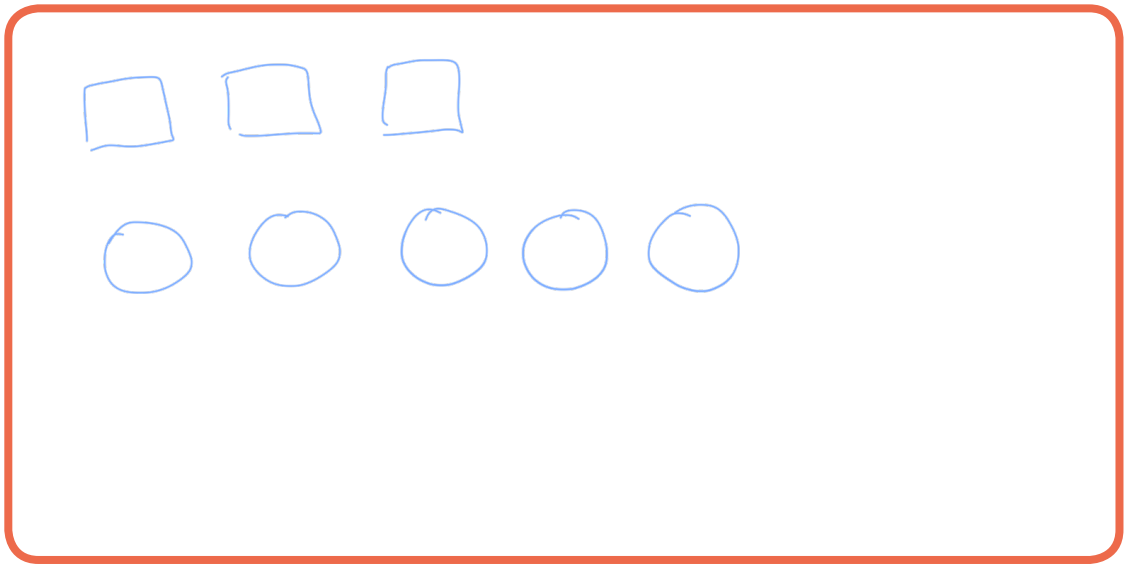

There are 8 shapes in total.

3 of the shapes are squares.

The rest are circles.

Draw a picture to show this.

How many circles are there? 5

Complete the number sentence.

3 + 5 = 8

5 Complete the number sentences.

4 + 1 = 5

4 + 0 = 4

3 + 1 = 4

5 = 1 + 4

© White Rose Maths 2019