Add more

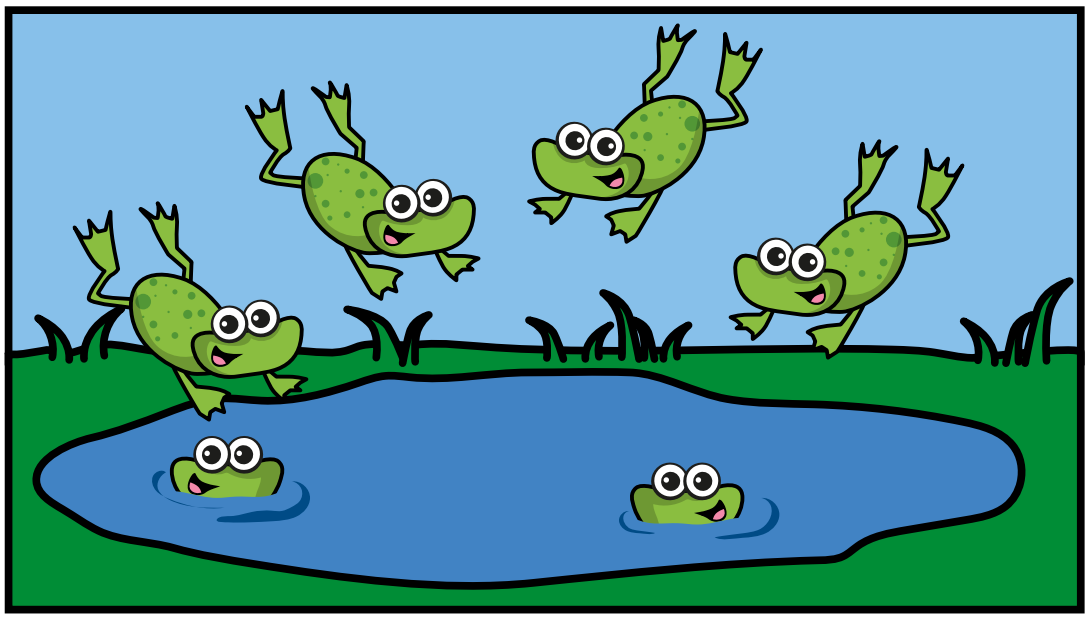

1 There are 2 frogs in a pond.

4 more frogs jump in the pond.

How many frogs are in the pond now?

☐ + ☐ = ☐

There are ☐ frogs in the pond now.

2

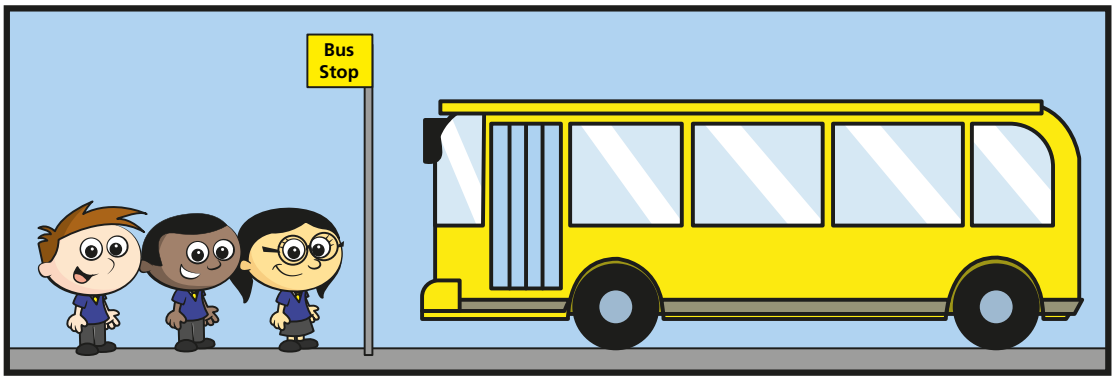

There are 5 children on the bus.

3 more children get on the bus.

How many children are on the bus now?

☐ + ☐ = ☐

There are ☐ children on the bus now.

3

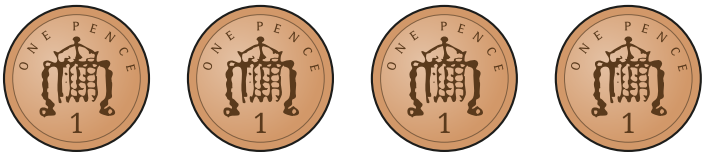

Mo has this money.

Ben gives Mo 5 more pennies.

How many pennies does Mo have now?

☐ + ☐ = ☐

Mo has ☐ pennies now.

4

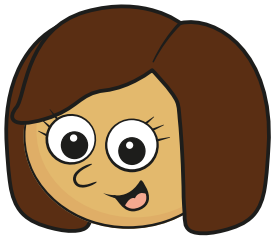

Kim has 3 coins.

Her mum gives her some more.

Now Kim has 8 coins.

a) How many coins does Kim's mum give her?

3 + ☐ = 8

b) Fill in the gaps to make up your own problem for a partner.

Kim has ☐ coins.

Her mum gives her some more.

Now Kim has ☐ coins.

How many coins does Kim's mum give her?

☐ + ☐ = ☐

© White Rose Maths 2019