# Recognising notes

**1**

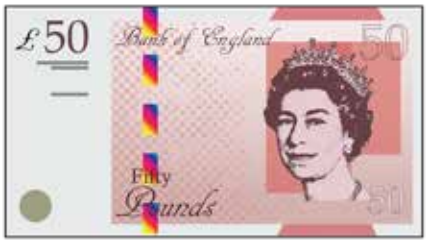

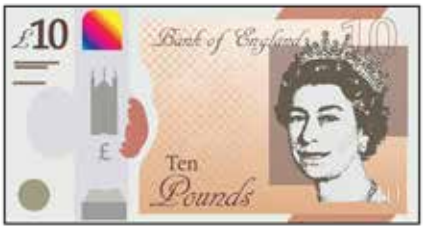

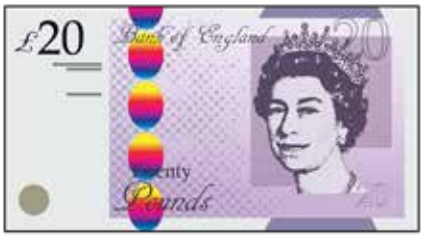

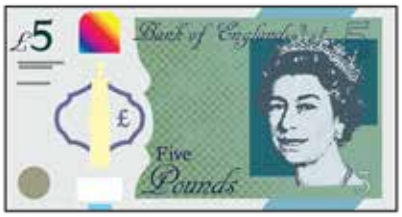

Match the note to its value.

| |
|---|
| 5 pounds |
| 20 pounds |
| 10 pounds |
| 50 pounds |

**2**

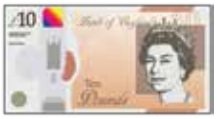

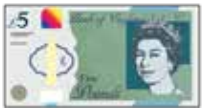

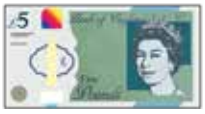

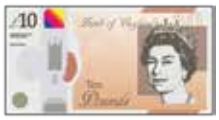

Dan has two £10 notes and one £5 note.

Circle the notes that Dan has.

**3**

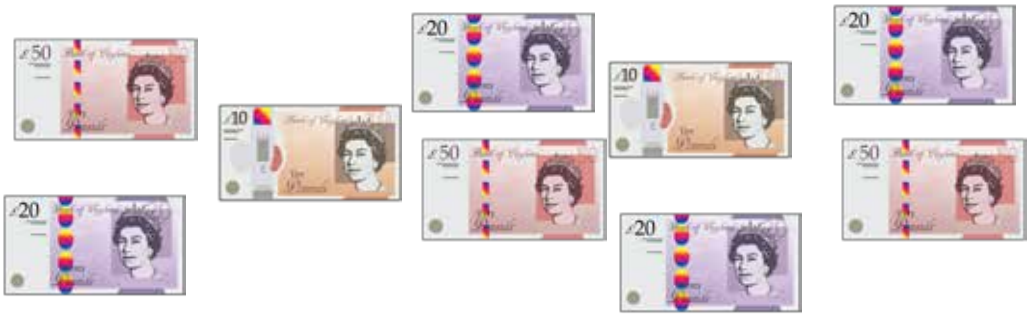

Here are some notes.

Complete the sentences.

There are ☐ £5 notes.

There are ☐ £10 notes.

There are ☐ £20 notes.

There are ☐ £50 notes.

**4** Tick the note with the smaller value.

**a)** 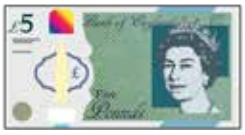 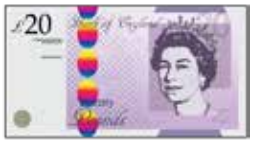

**b)** 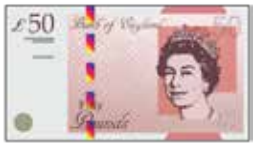 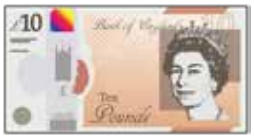

**c)** 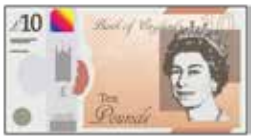 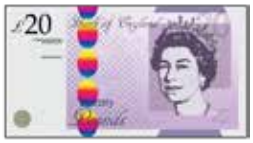

**5** Write <, > or = to compare the amounts.

**a)** 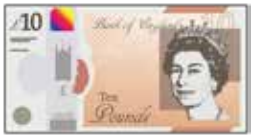 ◯ 50 pounds

**b)** 20 pounds ◯ 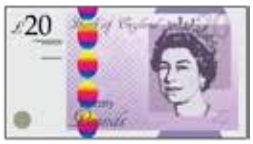

**c)** 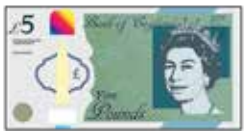 ◯ 10 pounds

**6**

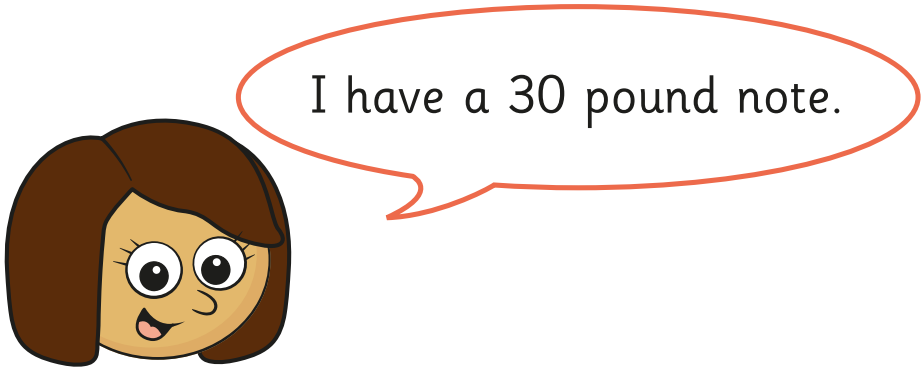

Kim has some money.

Do you agree with Kim? _____

Talk about your answer.

© White Rose Maths 2020