Make doubles

1 Complete the sentences.

Use the pictures to help you.

a)

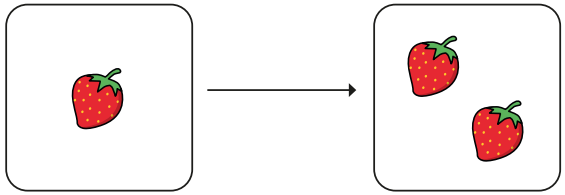

Double 1 is ☐

b)

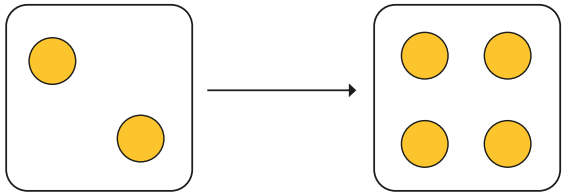

Double 2 is ☐

c)

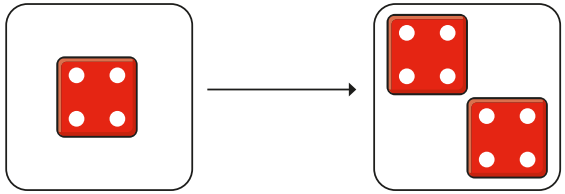

Double ☐ is ☐

d)

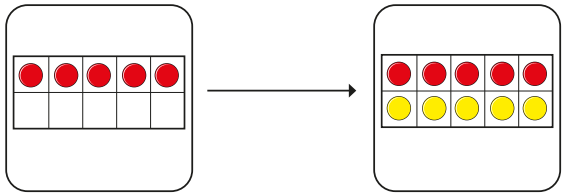

Double ☐ is ☐

2 Match the doubles to the additions.

Double 3	6 + 6
Double 6	7 + 7
Double 10	3 + 3
Double 7	10 + 10

3 Fill in the gaps.

a) Double 15 is ☐

b) Double 11 is ☐

c) Double 12 is ☐

d) Double 20 is ☐

e) Double ☐ is 8

f) Double ☐ is 16

4

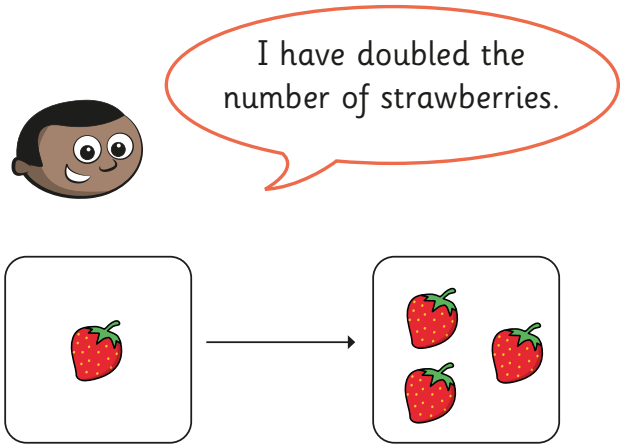

Do you agree with Mo?_____

Talk about it with a partner.

© White Rose Maths 2020