Flashback 4

Year 2 | Week Beg: 1/3/21 | Day 1

1)

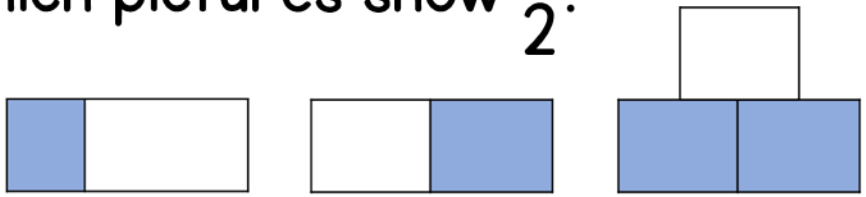

Which pictures show $\frac{1}{2}$?

2)

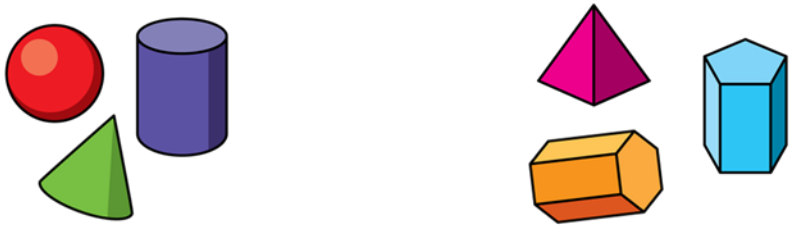

How have the shapes been sorted?

3)

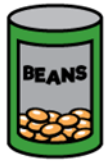

What shape is the tin?

4)

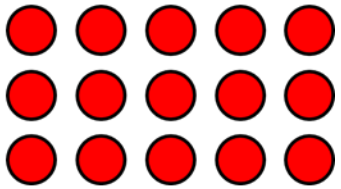

What multiplications are shown by the array?

5)

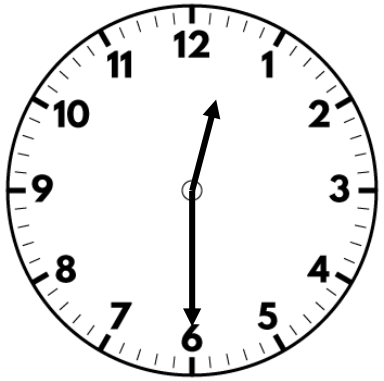

White Rose Maths