Flashback 4

Year 2 | Week Beg: 8/2/21 | Day 3

1)

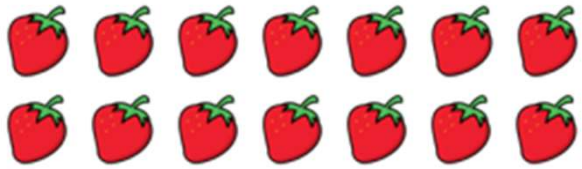

How many strawberries are there?

□ + □ = □

□ × □ = □

2)

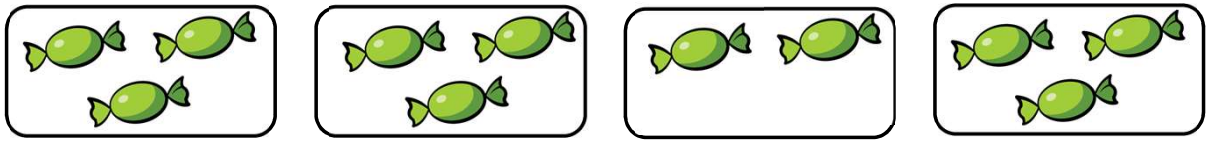

Which is the unequal group?

3) £5 + 32p = £5 + 20p + □

4)

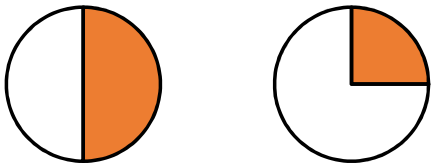

Which shows one quarter?

White Rose Maths